How many watermelons' worth of volume?

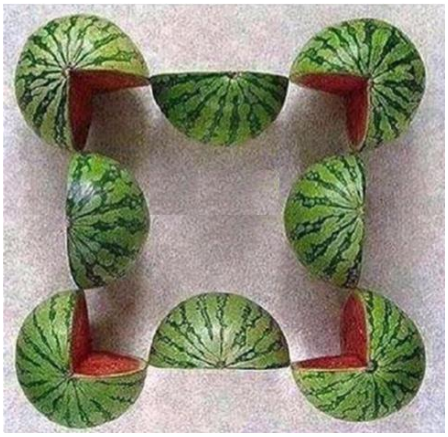

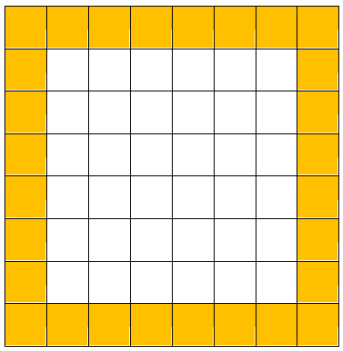

How many watermelons were used?

How many shaded border tiles are there for an $n \times n$ grid?

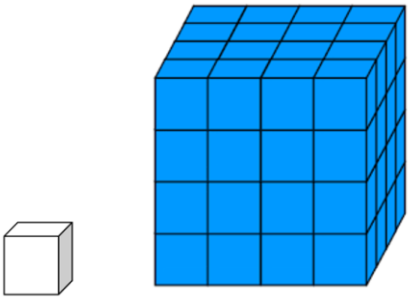

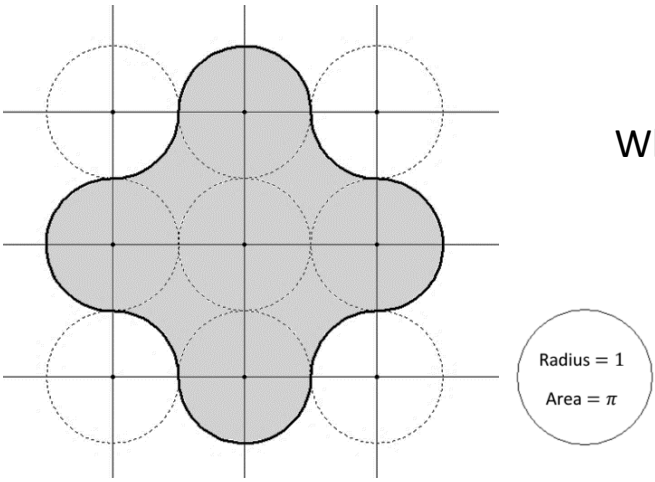

An $n \times n \times n$ cube is dipped in blue paint. How many of the small cubes get pain on them?

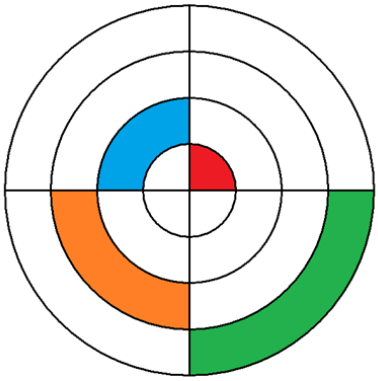

What's the area of the shaded region?

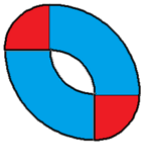

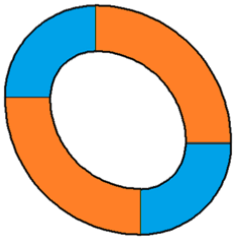

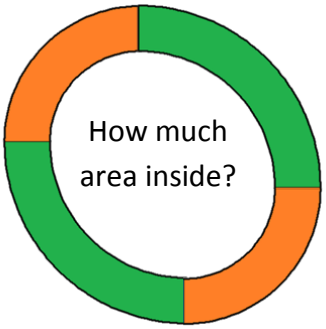

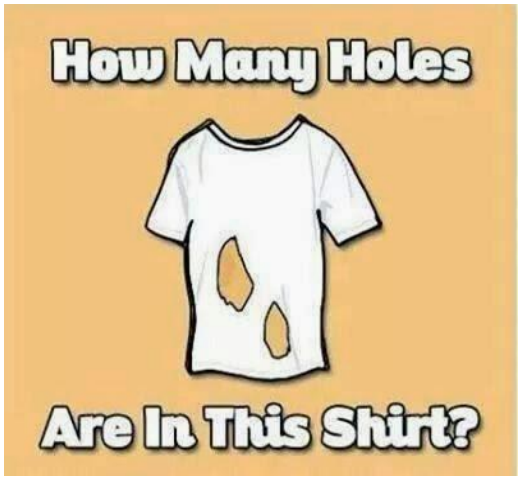

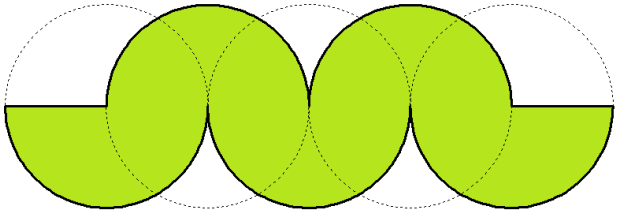

How much area is shaded?

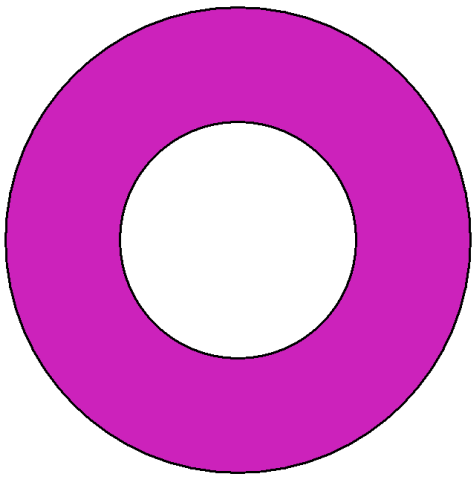

The outer and inner radii are increased by the same amount. What is the effect on the perimeter?